4. Addition and Subtraction up to 10

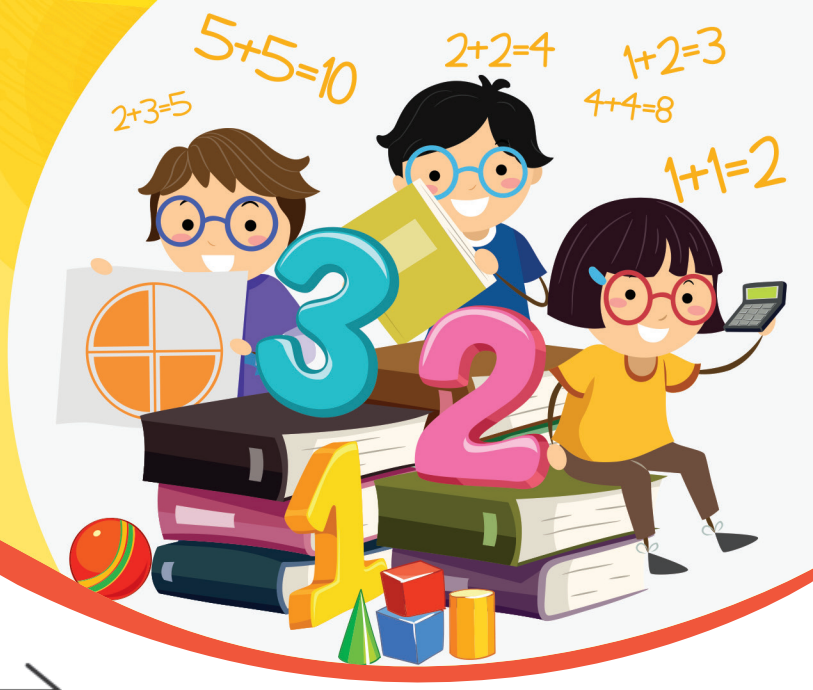

Q1.

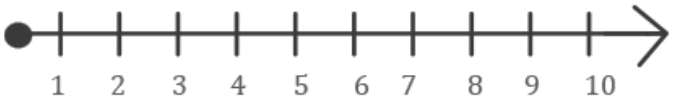

Add on the number line and fill in the blank:

2 + 4 = _

Q2. Add horizontally:

a. 5 + 2 = _

b. 7 + 3 = _

Q3. Add vertically:

a.
```
   6
 + 2
----------
----------
```

b.
```
   3
 + 4
----------
----------
```


Copyright © 2017 Macmillan Publishers India Private Limited. All rights reserved.

Q4.

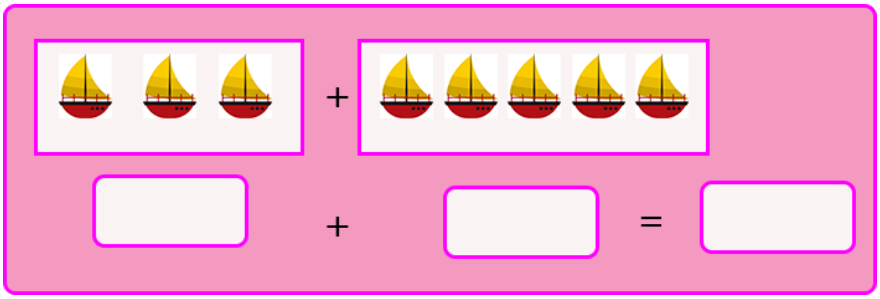

Count the ships and fill in the blanks. Add up to find the sum.

Q5.

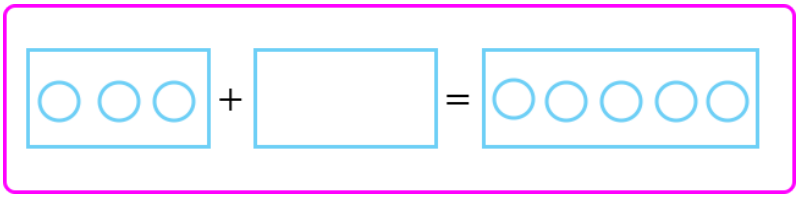

Draw circles so that the statement becomes true.

Q6.

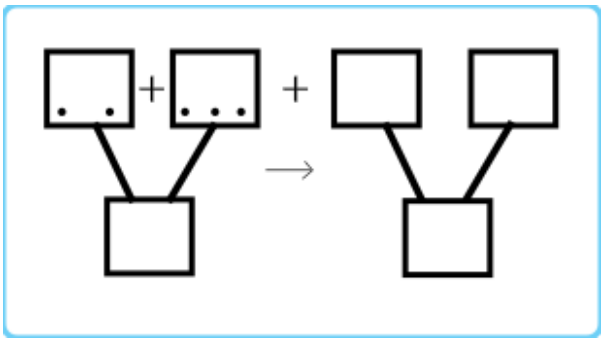

Count the number of dots in the top two squares and draw the sum of the dots in the bottom square. Write the corresponding numbers on the right.

Q7. Fill in the blanks with the correct number:

a. $2 + 3 + 1 =$ __

b. $4 + 1 + 2 =$ __

Q8.

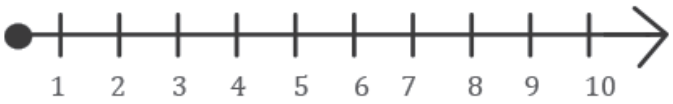

Subtract on the number line and fill in the blank:

$7 - 3 =$ __

Copyright © 2017 Macmillan Publishers India Private Limited. All rights reserved.

Q9. Subtract and match the correct answer:

a. 7 – 2	1
b. 8 – 6	6
c. 9 – 3	2
d. 5 – 4	5

Q10. Subtract:

a.
```
   8
 - 5
----------
----------
```

b.
```
   6
 - 4
----------
----------
```

Q11. Tick the expression which correctly depicts the following statement. Subtract and write the difference:

Subtract 2 from 9:

☐ 2 – 9 = _

☐ 9 – 2 = _

Q12. Fill in the blanks with the correct number:

a. 4 + _ = 6

b. _ + 3 = 7

Copyright © 2017 Macmillan Publishers India Private Limited. All rights reserved.

Q13. Write 'T' for true and 'F' for false:

a. $2 + 3 = 3 + 2$ ☐

b. $2 + 4 = 4 + 1$ ☐

Q14.

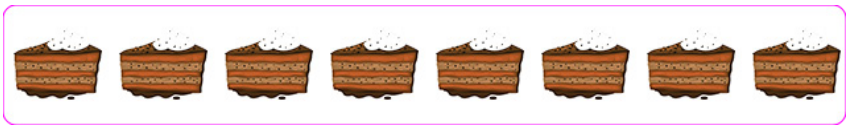

Cross out the pictures and subtract:

8 – 3 = ___

Q15.

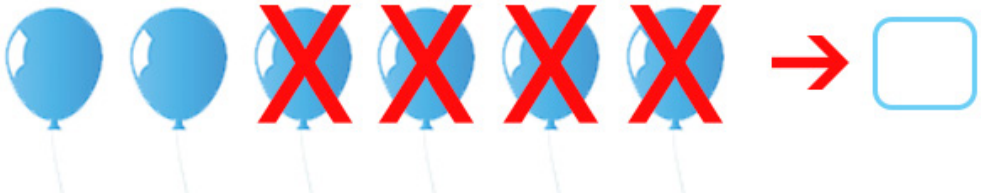

Subtract and fill in the blank. Draw the number of balloons left in the box:

6 – 4 = ___

Copyright © 2017 Macmillan Publishers India Private Limited. All rights reserved.

Answers

1.

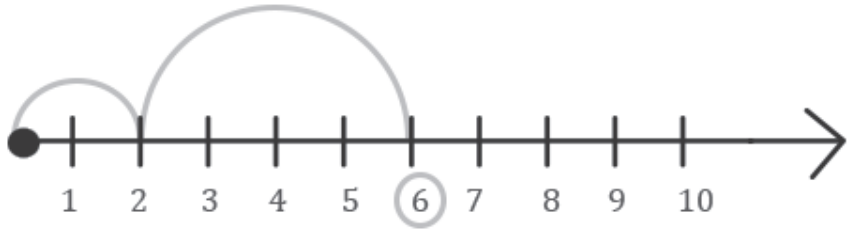

$2 + 4 = 6$

2. a. 7

   b. 10

3. a. 8

   b. 7

4. $3 + 5 = 8$

5.

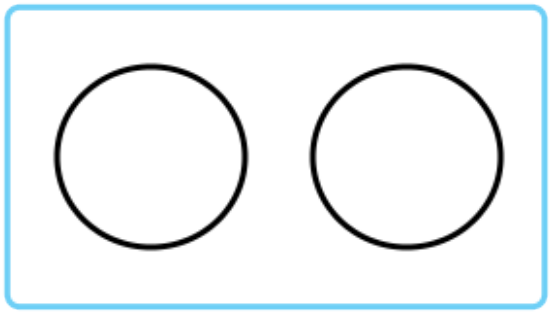

Copyright © 2017 Macmillan Publishers India Private Limited. All rights reserved.

6.

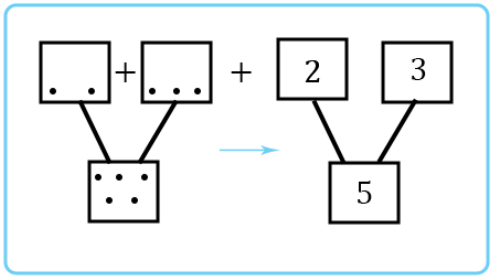

7. a. 6

b. 7

8.

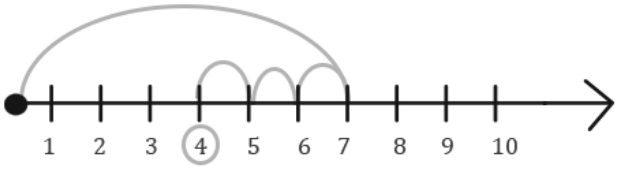

7 – 3 = 4

9.

a. 7 – 2	5
b. 8 – 6	2
c. 9 – 3	6
d. 5 – 4	1

10. a. 3

b. 2

Copyright © 2017 Macmillan Publishers India Private Limited. All rights reserved.

11. 9 – 2 = 7

12. a. 2

b. 4

13. a. T

b. F

14.

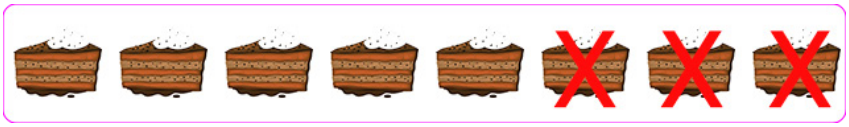

8 – 3 = __5__

15.

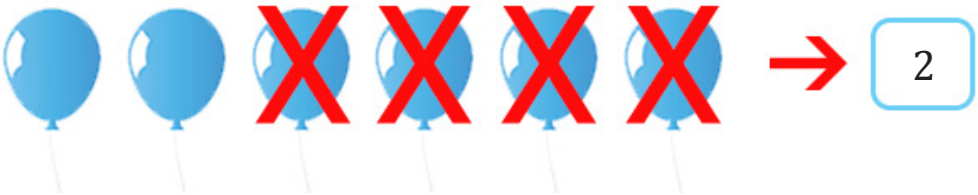

6 – 4 = __2__

Copyright © 2017 Macmillan Publishers India Private Limited. All rights reserved.